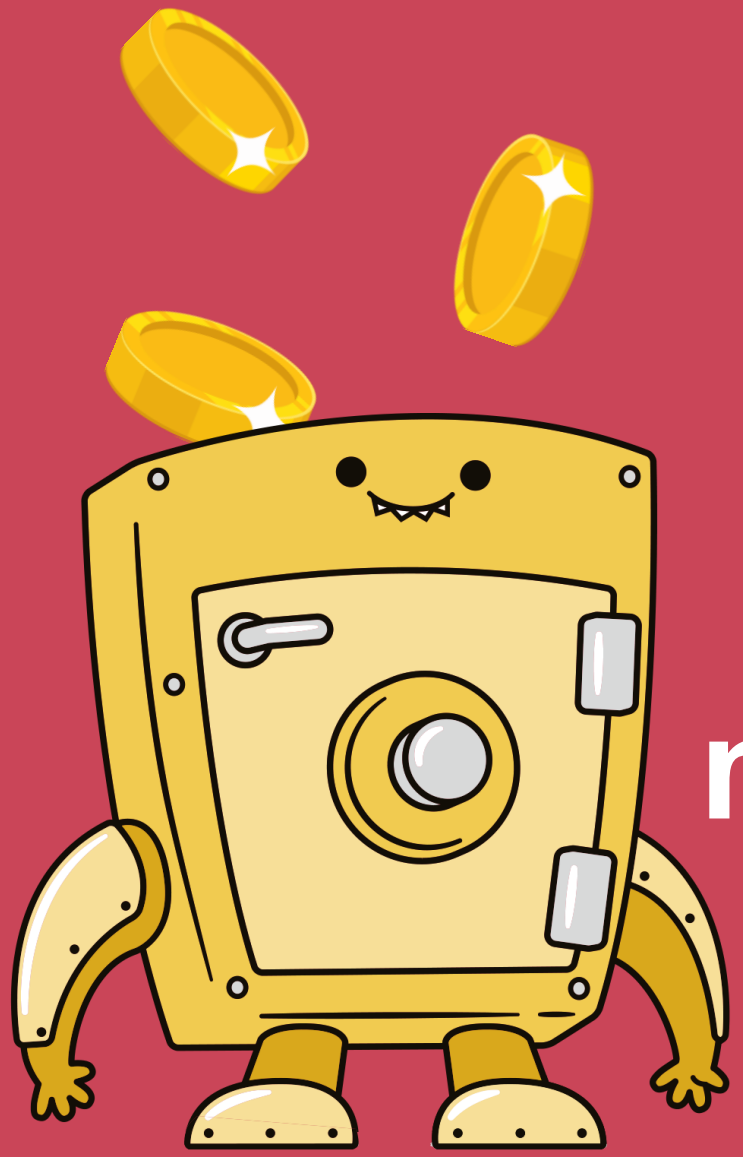

Quiz

What coins and notes do we use?

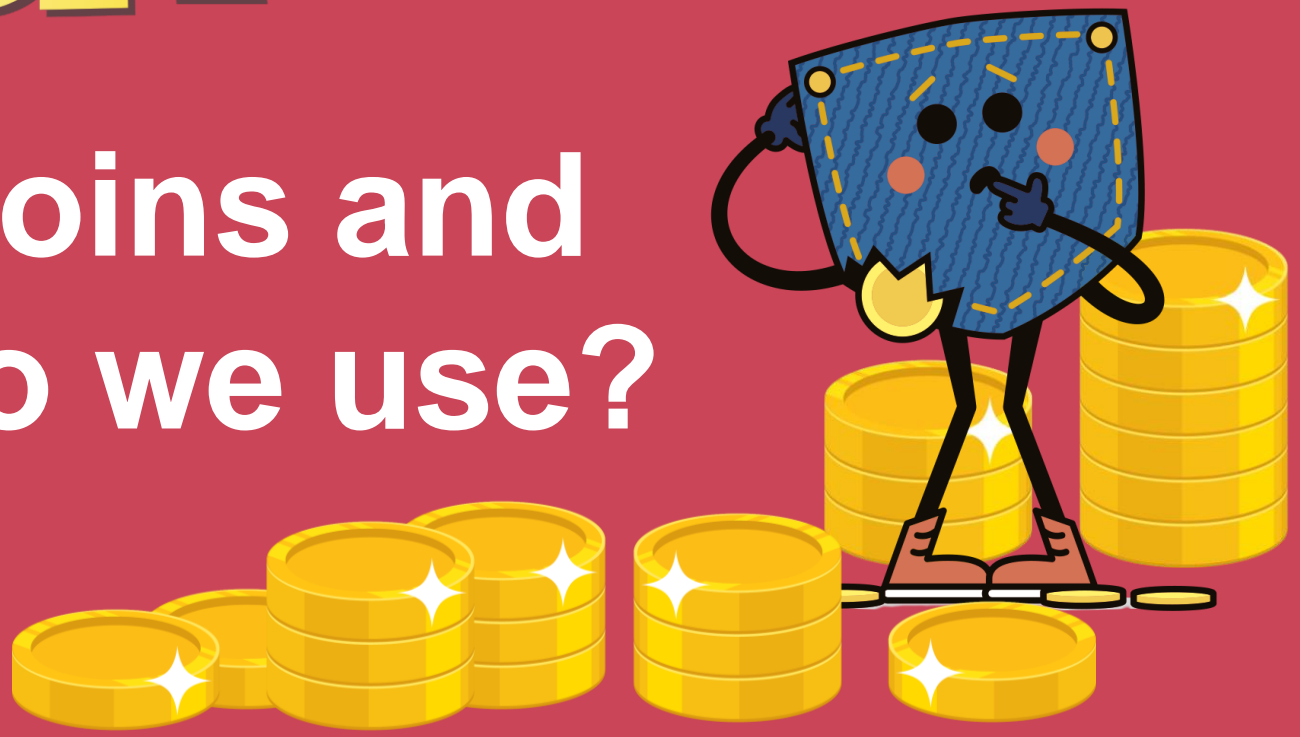

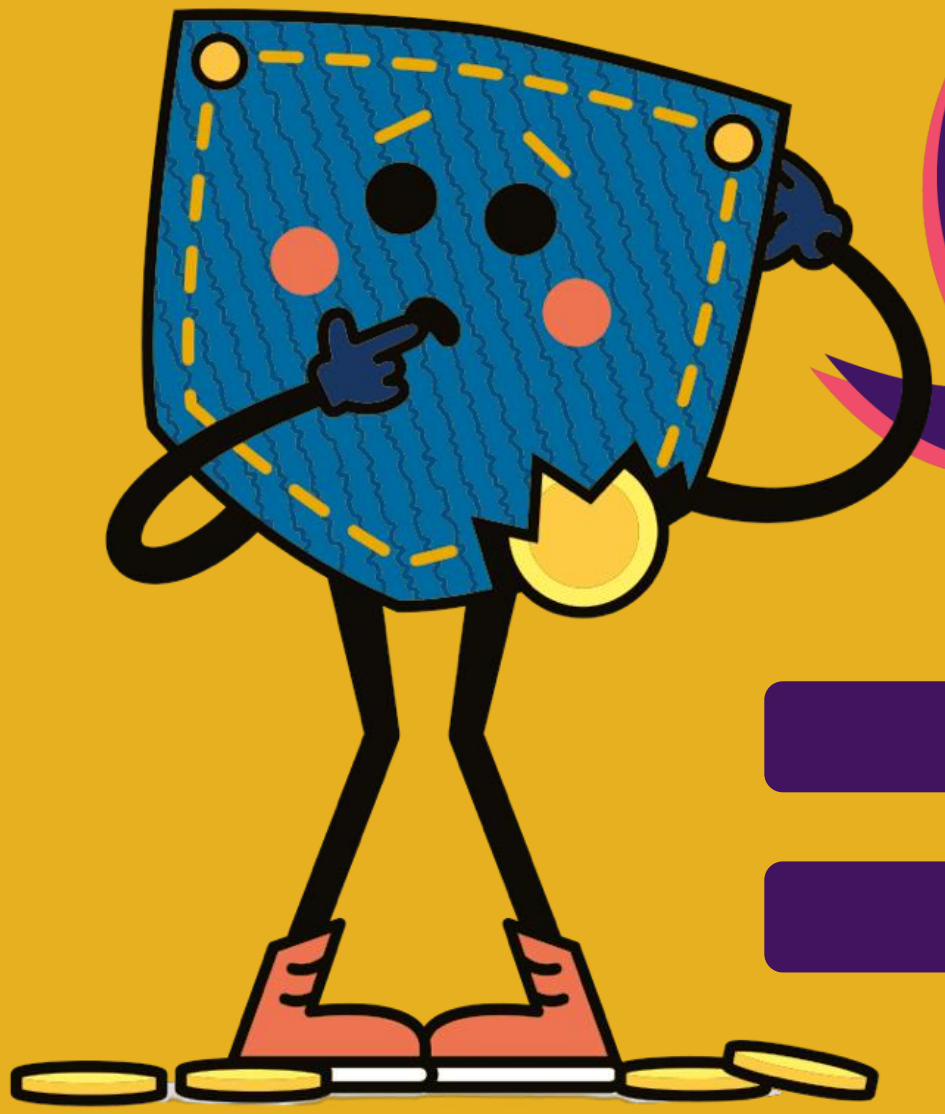

Question 1
Which of these is NOT a real coin?

A. 10p

B. 20p

C. 30p

D. 50p

In Britain, we don't have a 30p coin.

Question 1

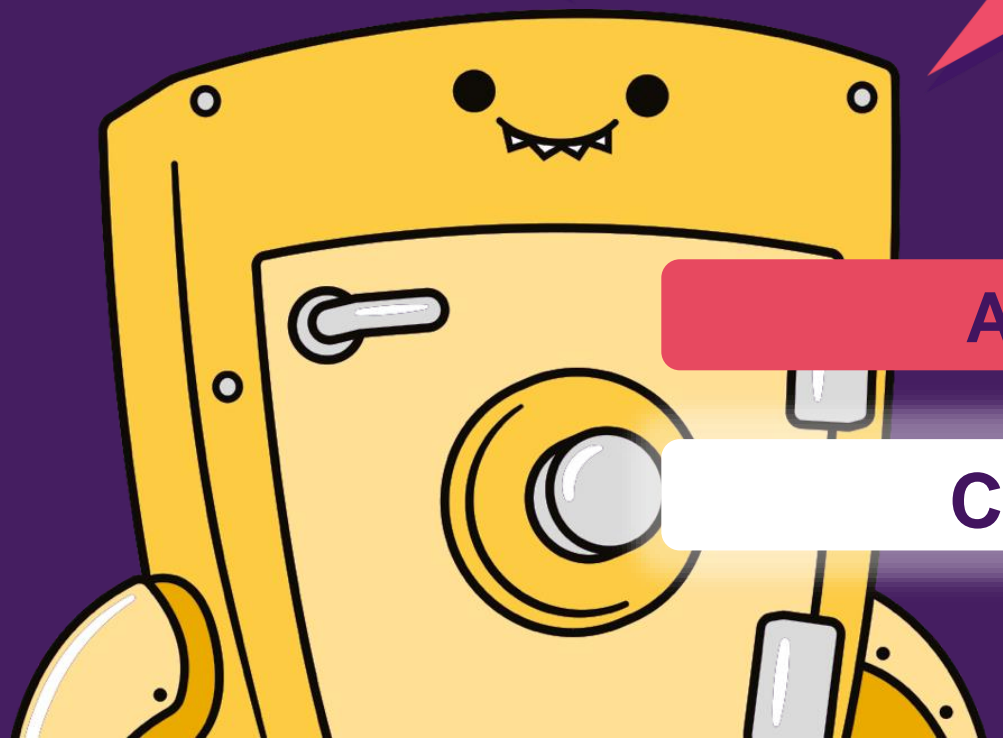

Which of these is NOT a real coin?

Answer:

A. 10p

B. 20p

C. 30p

D. 50p

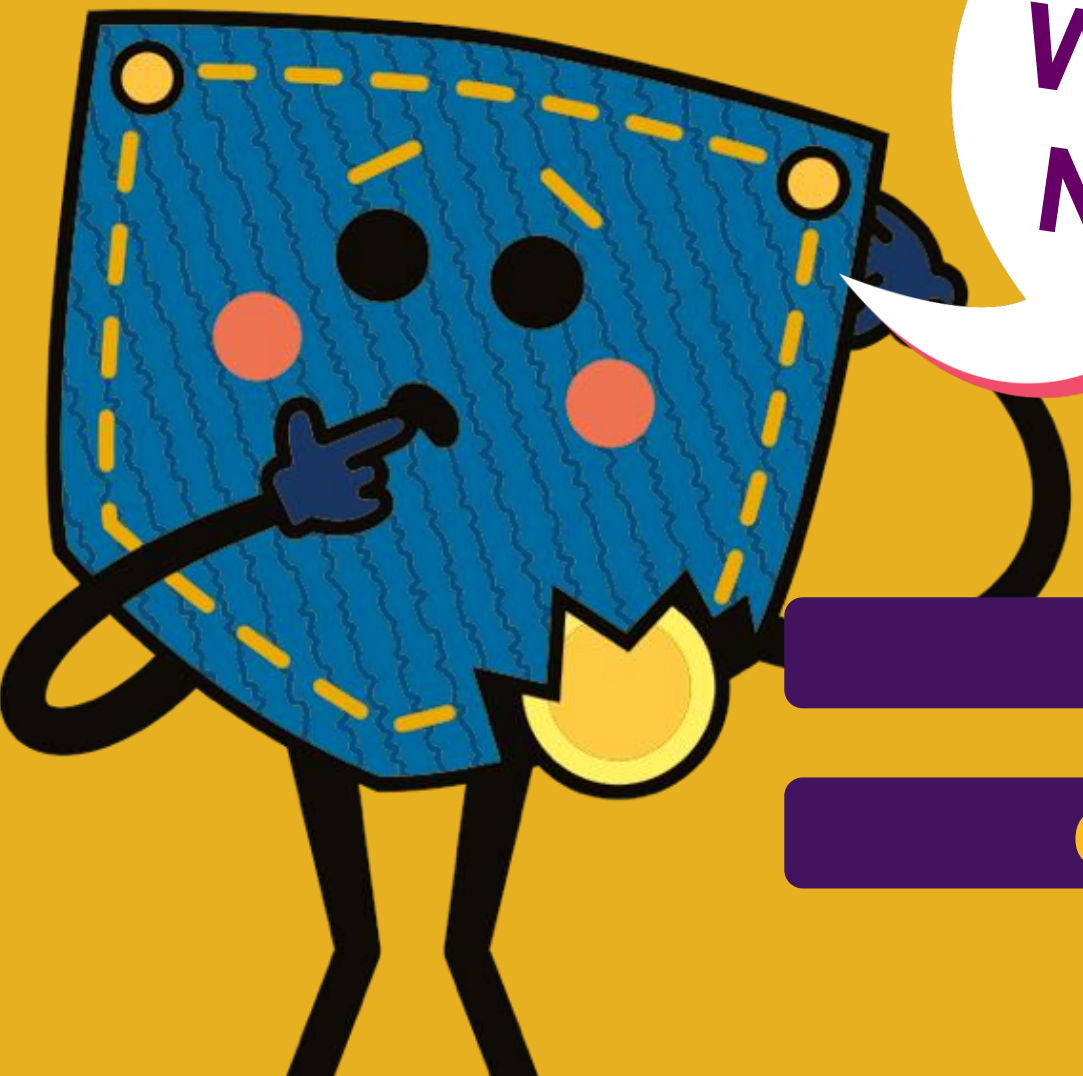

Question 2

Which of these is NOT a real coin?

A. 5p

B. 15p

C. 20p

D. 50p

In Britain, we don't have a 15p coin.

Question 2

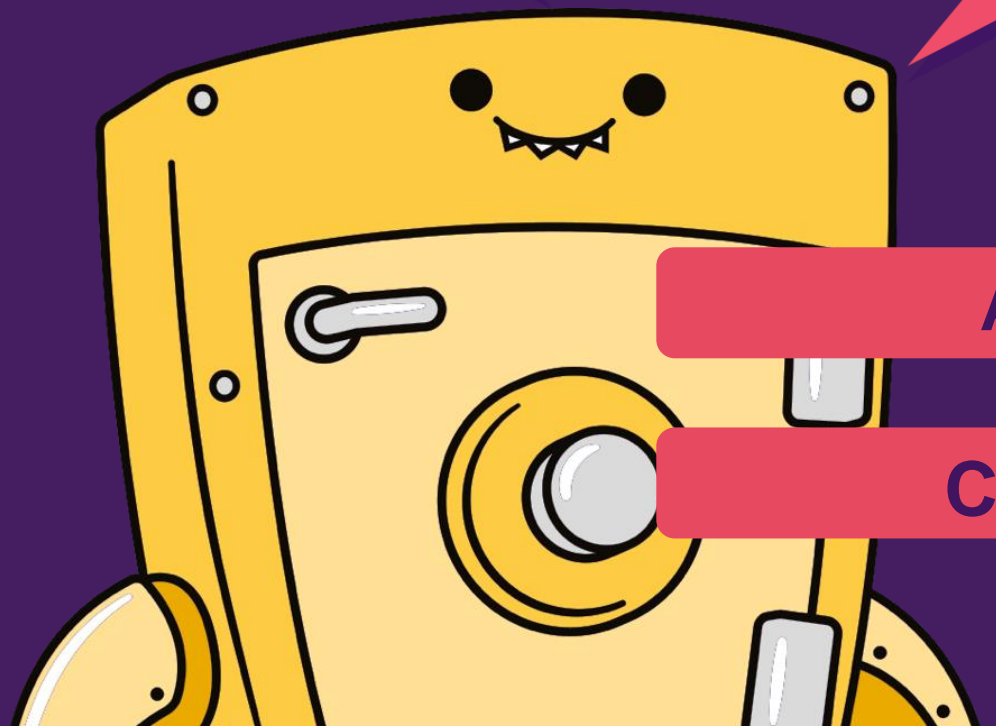

Which of these is NOT a real coin?

Answer:

A. 5p

B. 15p

C. 20p

D. 50p

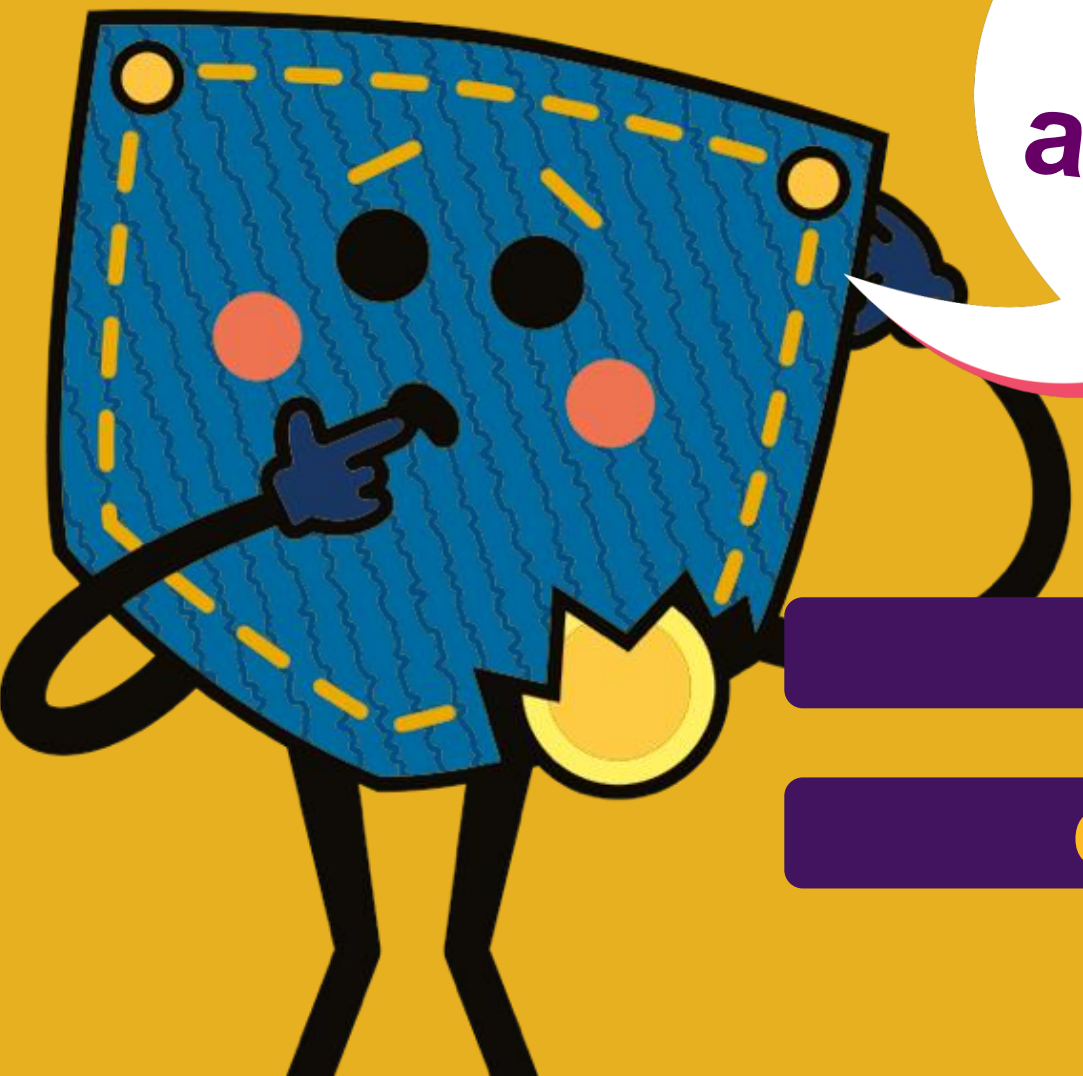

Question 3

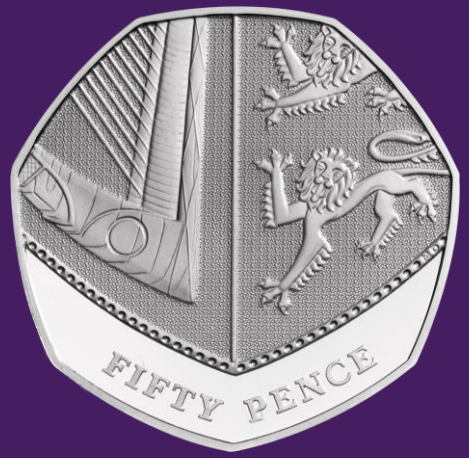

Which of these amounts do we have a real coin for?

A. 30p

B. 67p

C. 50p

D. 23p

In the UK we have a coin worth 50p

Question 3

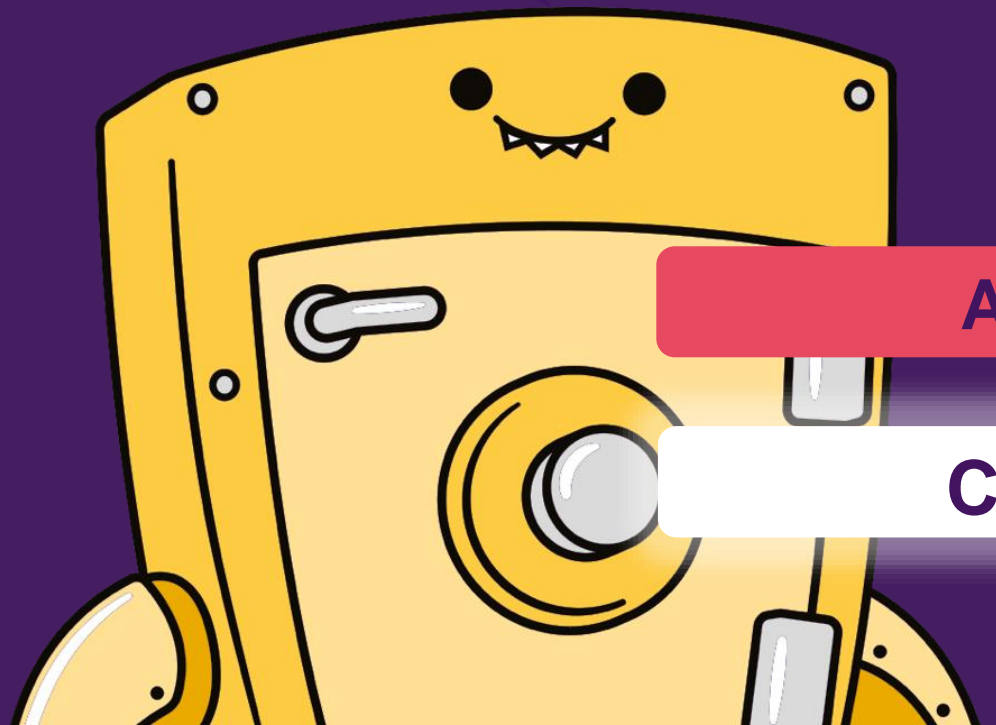

Which of these amounts do we have a real coin for?

Answer:

A. 30p

B. 67p

C. 50p

D. 23p

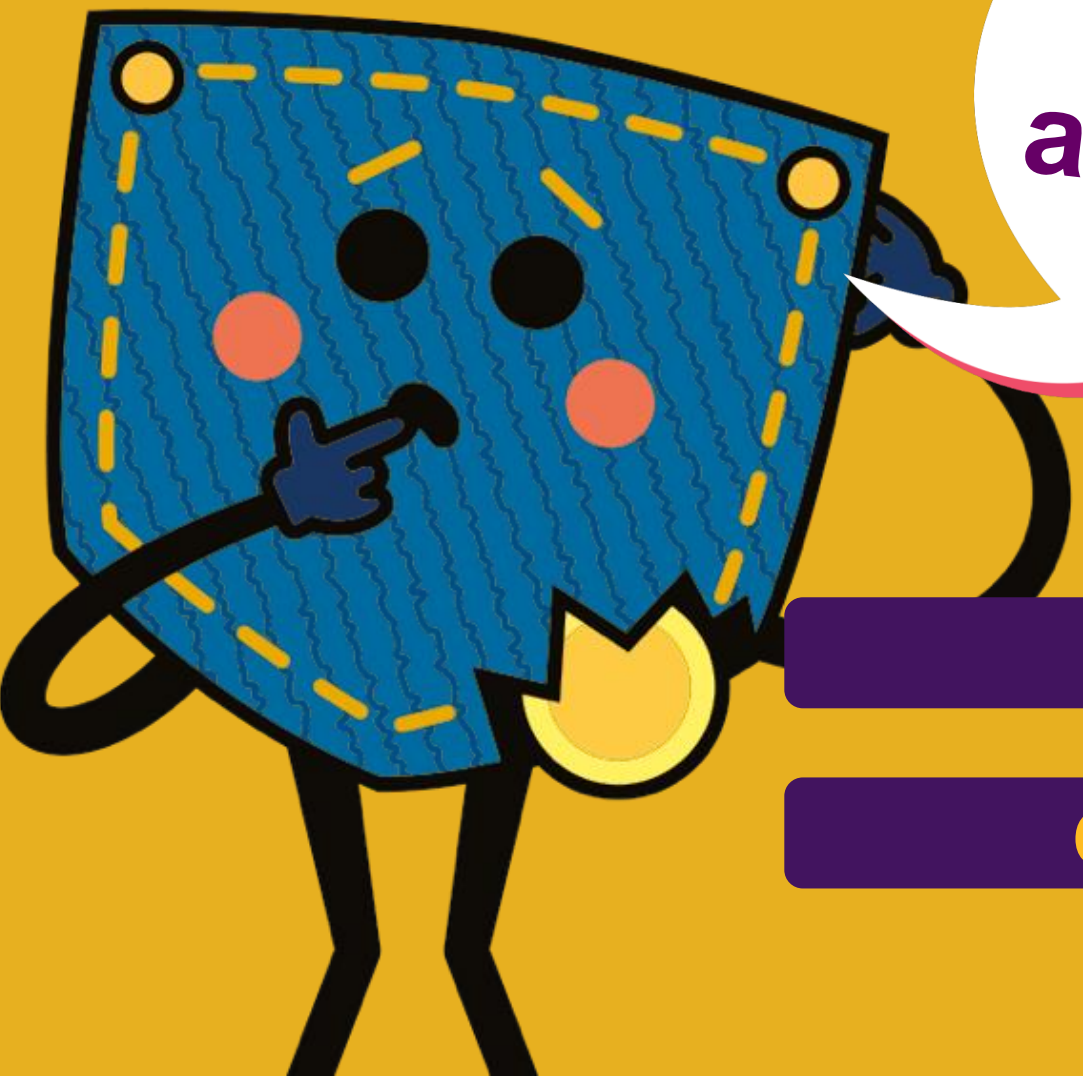

Question 4

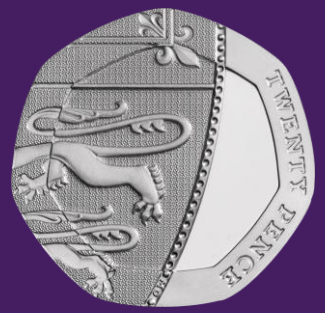

Which of these amounts do we have a real coin for?

A. 7p

B. 20p

C. 80p

D. 55p

In the UK we have a coin worth 20p

Question 3

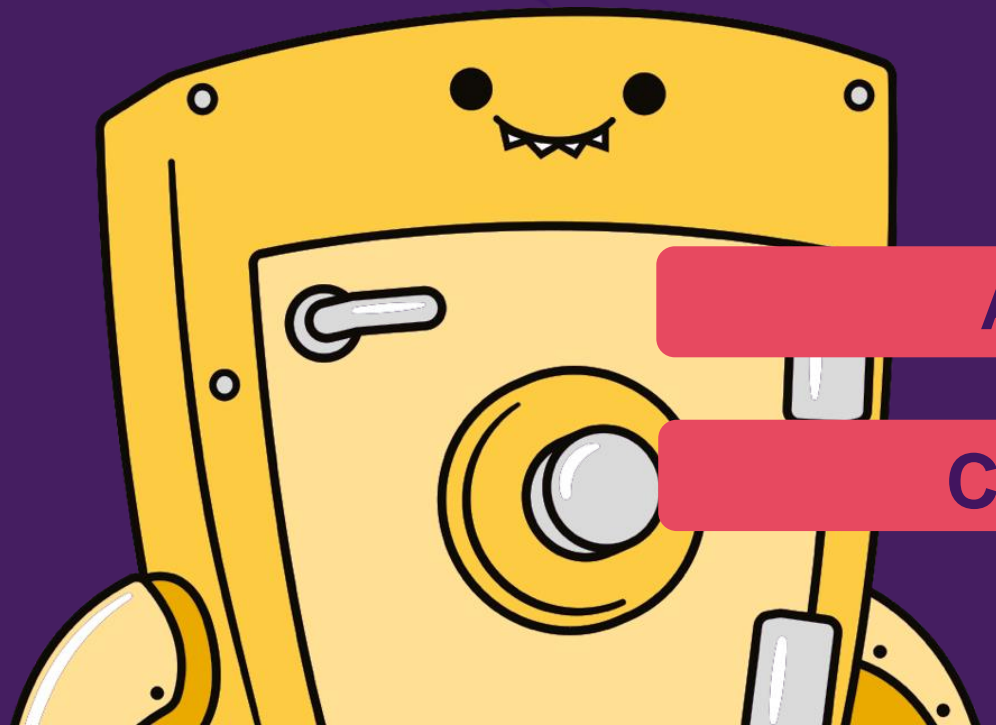

Which of these amounts do we have a real coin for?

Answer:

A. 7p

B. 20p

C. 80p

D. 55p

Question 5

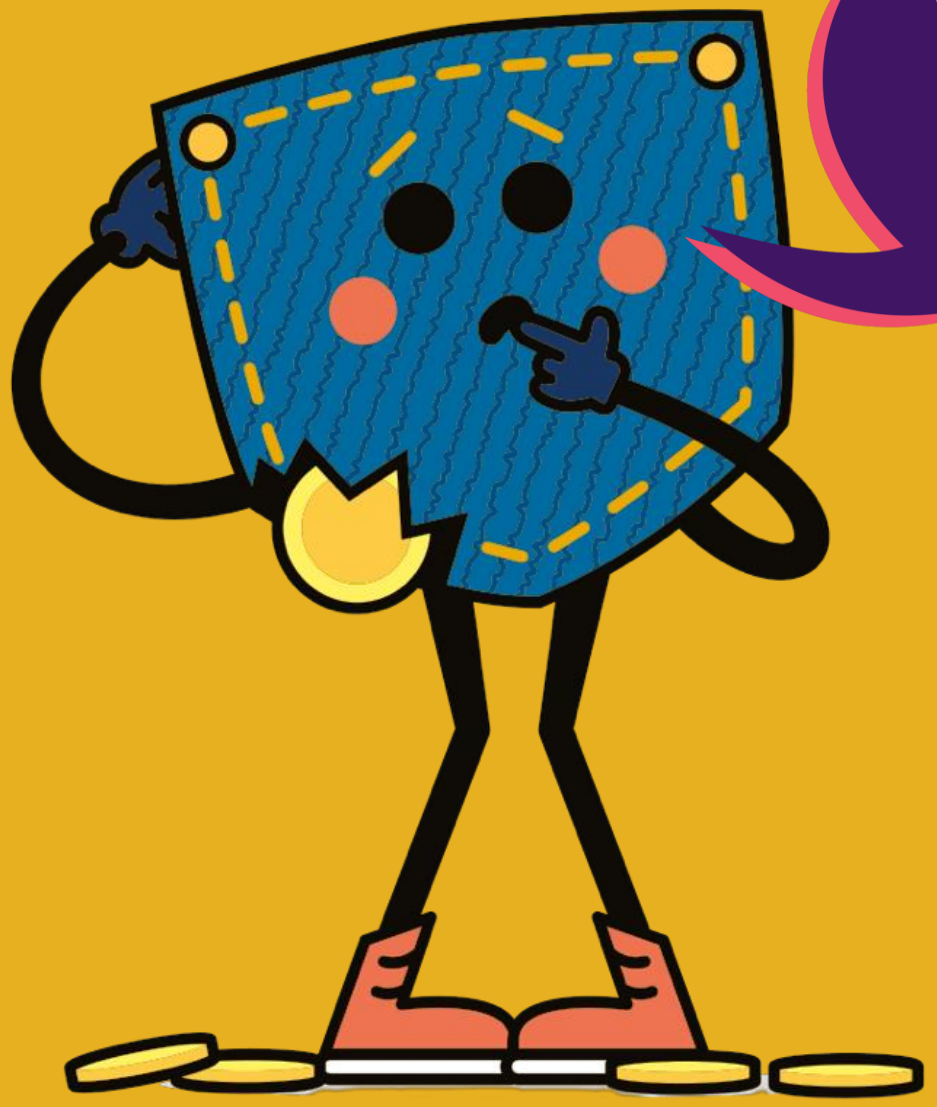

What should you always do when you buy something in a shop?

A. Check the time

B. Check your change

C. Ask the person's name

D. Sing a song

MoneySense
Making sense of money

You should always make sure you have been given the right change, before you leave the shop.

Question 5

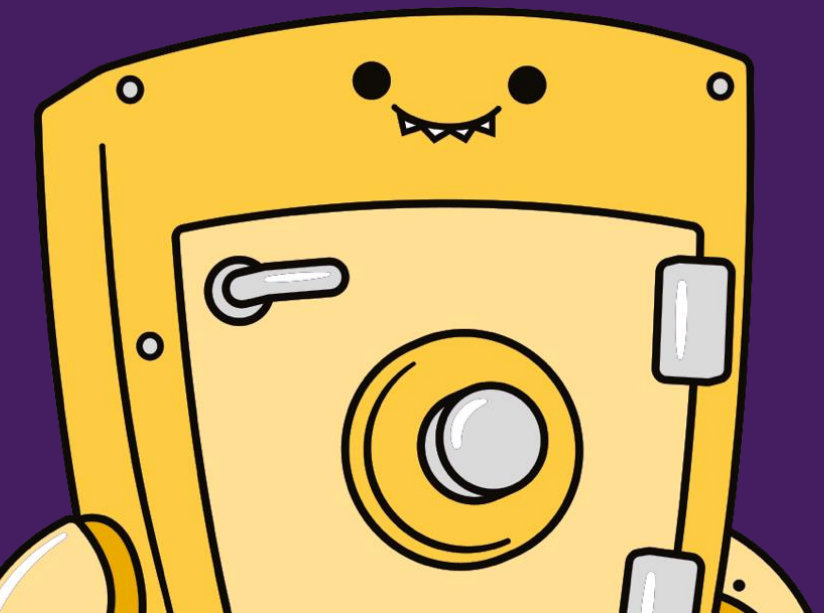

What should you always do when you buy something in a shop?

Answer:

A. Check the time

B. Check your change

C. Ask the person's name

D. Sing a song